Name : _____ Score : _____

Teacher : _____ Date : _____

Single Line Graph Comprehension

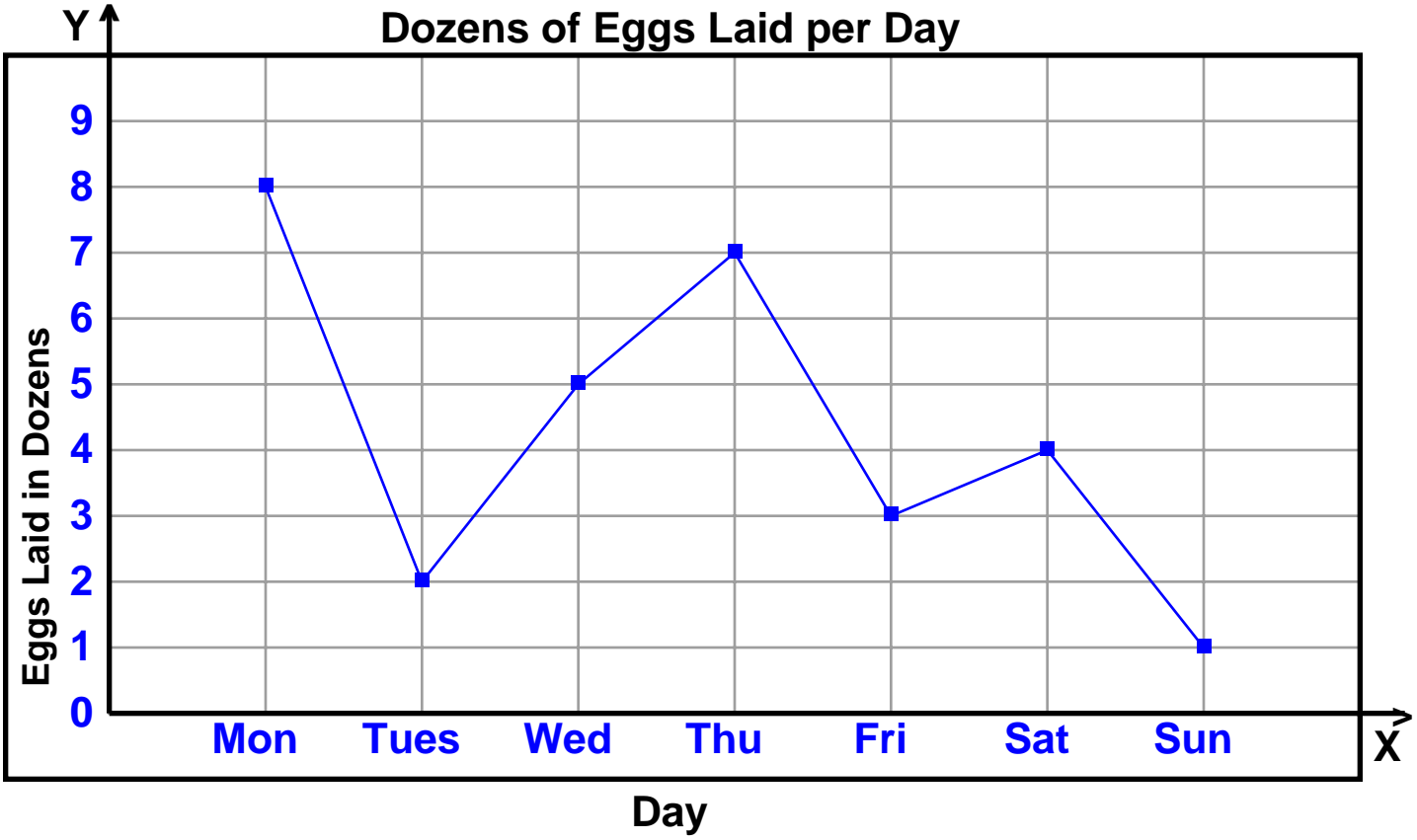

Graph the given information as a line graph.

How many eggs were laid on Sun and Sat in total? _____

How many more eggs were laid on Mon than on Sun? _____

How many eggs were laid on Thu, Tues, and Fri? _____

The following week, twice the number of eggs were laid than the previous. _____
How many eggs were laid during the upcoming week?

Were more eggs laid on Mon or on Thu? _____

Math-Aids.Com
Graph Worksheets

Name : _____ Score : _____

Teacher : _____ Date : _____

Single Line Graph Comprehension

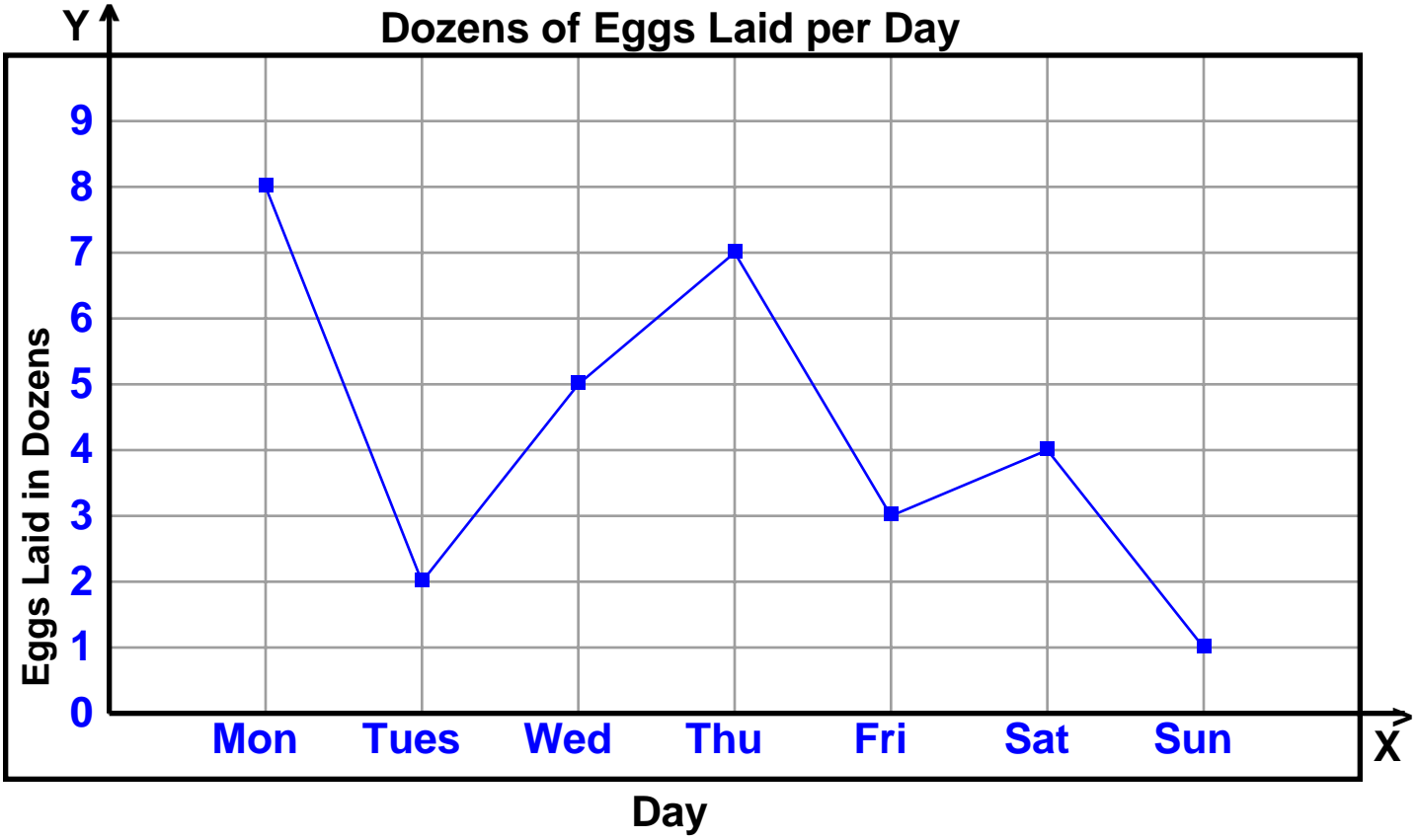

Graph the given information as a line graph.

How many eggs were laid on Sun and Sat in total? 60

How many more eggs were laid on Mon than on Sun? 84

How many eggs were laid on Thu, Tues, and Fri? 144

The following week, twice the number of eggs were laid than the previous. How many eggs were laid during the upcoming week? 720

Were more eggs laid on Mon or on Thu? Mon

Math-Aids.Com
Graph Worksheets