Name : _____ Score : _____

Teacher : _____ Date : _____

Single Line Graph Comprehension

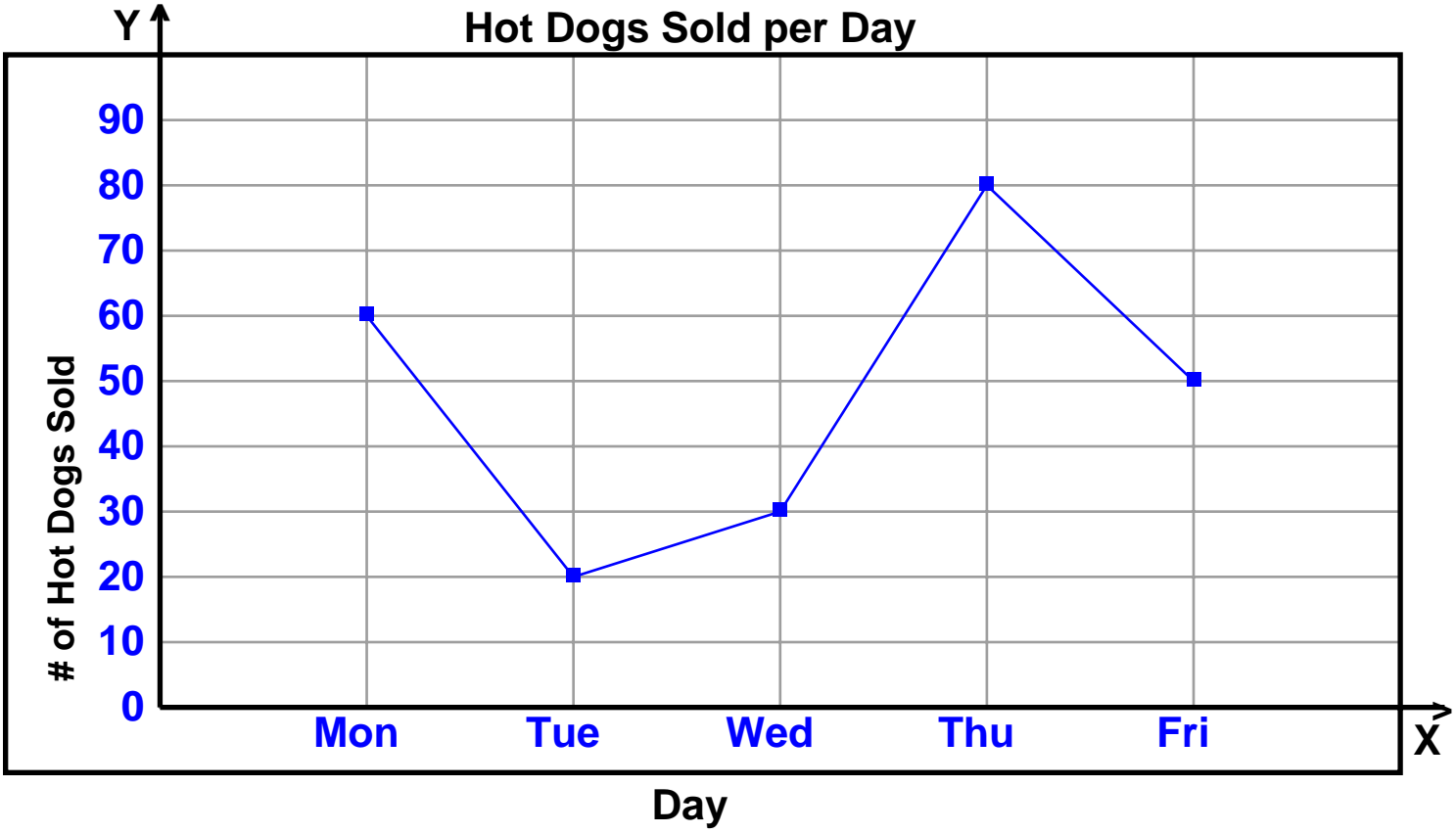

Graph the given information as a line graph.

How many hot dogs were sold on Mon? _____

How many hot dogs were sold on Thu? _____

Did the number of hot dogs sold incr. or decr. between Tue and Wed? _____

Were more hot dogs sold in Wed or Tue? _____

Which day had the fewest number of hot dogs sold? _____

Math-Aids.Com
Graph Worksheets

Name : _____ Score : _____

Teacher : _____ Date : _____

Single Line Graph Comprehension

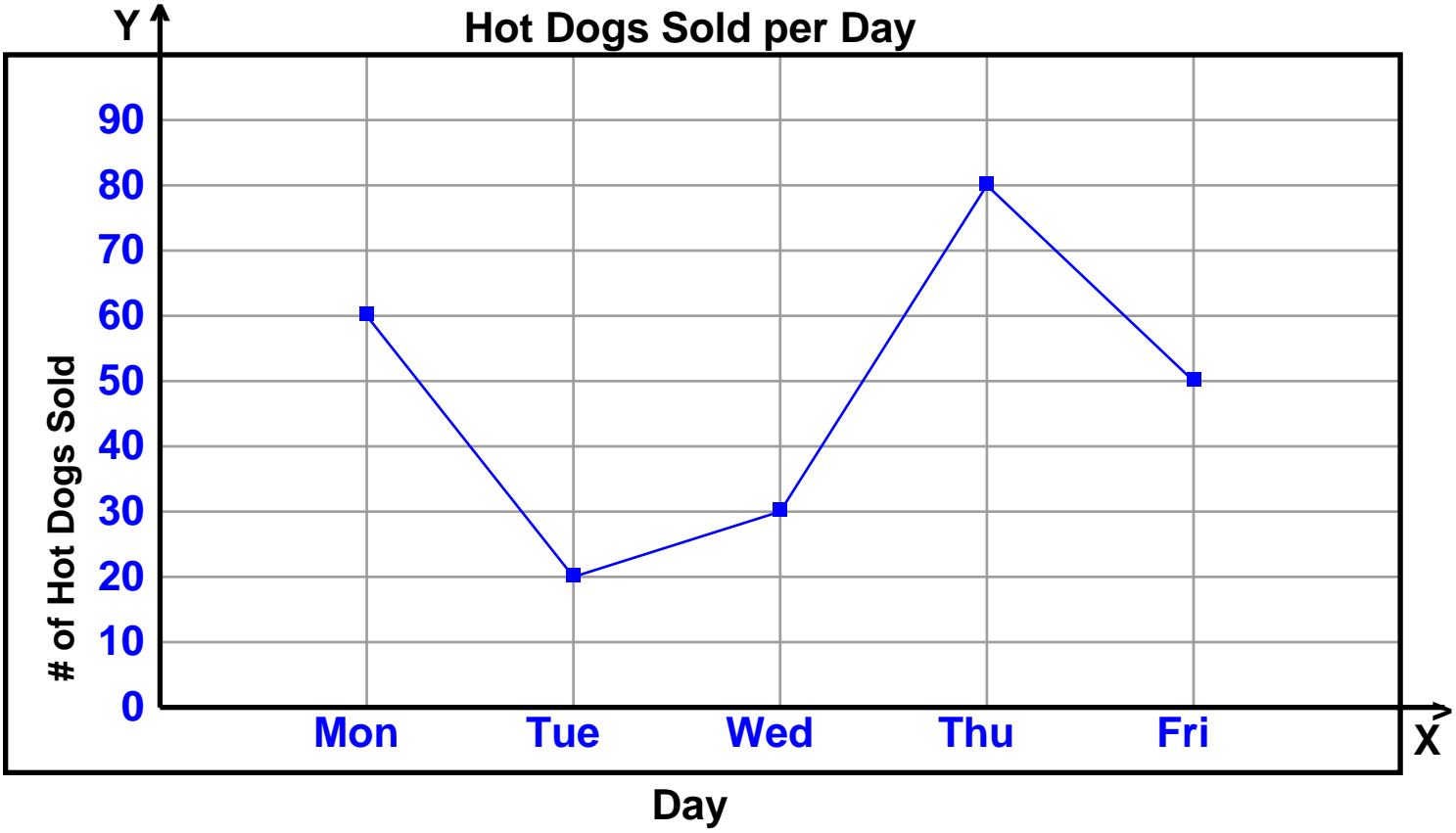

Graph the given information as a line graph.

How many hot dogs were sold on Mon? 60

How many hot dogs were sold on Thu? 80

Did the number of hot dogs sold incr. or decr. between Tue and Wed? Increase

Were more hot dogs sold in Wed or Tue? Wed

Which day had the fewest number of hot dogs sold? Tue

Math-Aids.Com
Graph Worksheets